Name: _____ Date: _____

Measurement – Time – Clock Face to the Hour

1. Write the time under each Clock
2.

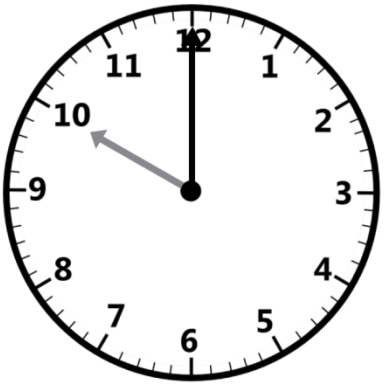

Match the Clock Face with the Correct Time

5:00

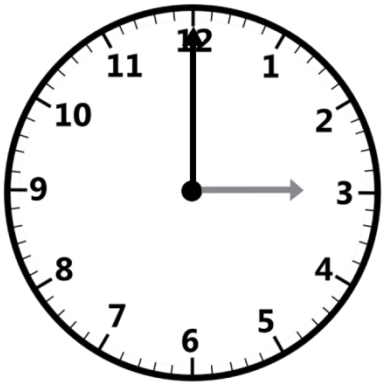

1:00

_____ O'Clock

_____ O'Clock

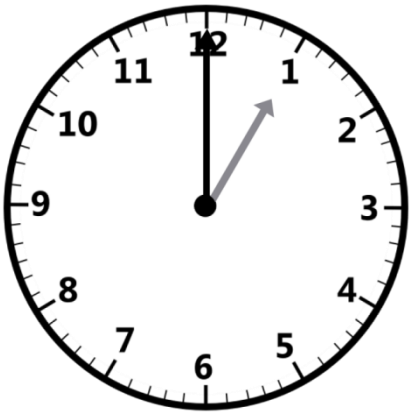

6:00

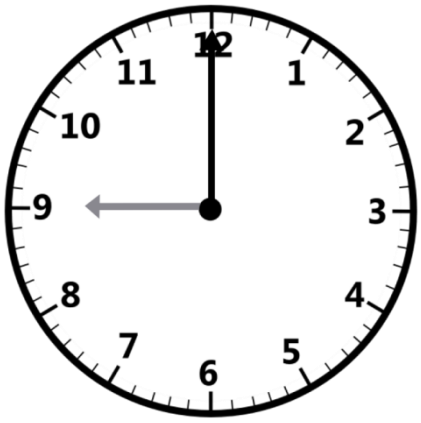

3:00

_____ O'Clock

_____ O'Clock

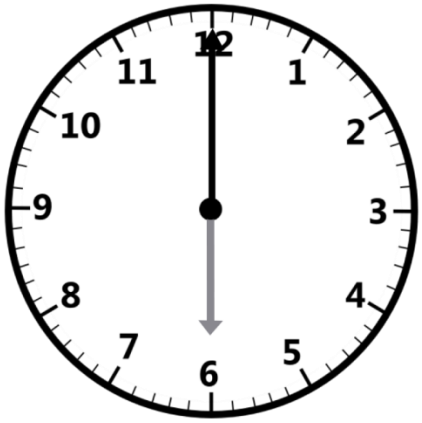

10:00

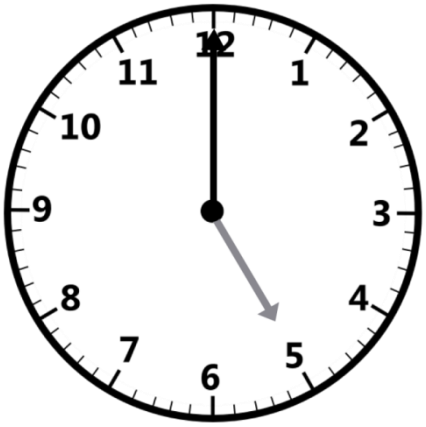

9:00

_____ O'Clock

_____ O'Clock

Name: _____ Date: _____

Measurement – Time – Clock Face to the Hour