Represent numbers to 10

Question 1

Which picture shows **4** jackets?

- 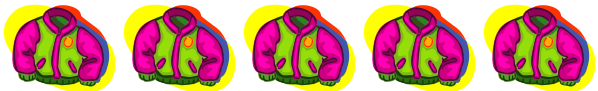
- 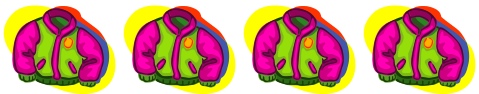
- 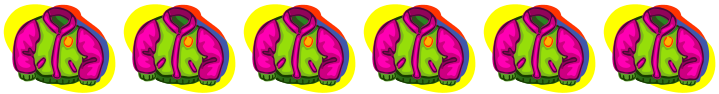

Qestion 2

Which picture shows **9 cars**?

- 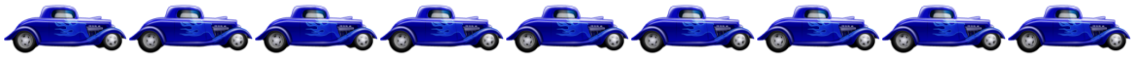
- 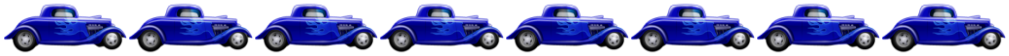
- 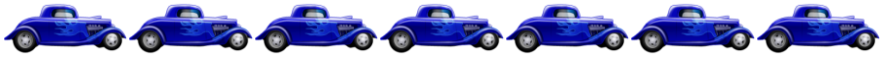

Question 3

Which picture shows **8** oranges?

- 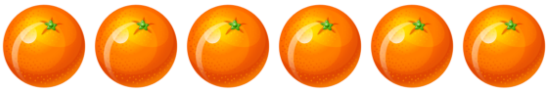
- 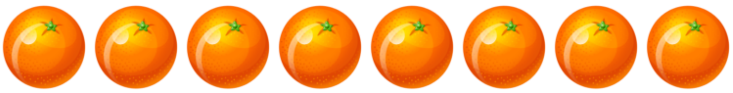
- 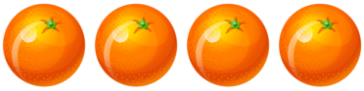

Question 4

Which picture shows **10 strawberries**?

- 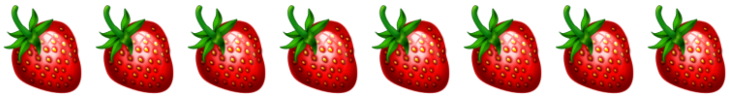
- 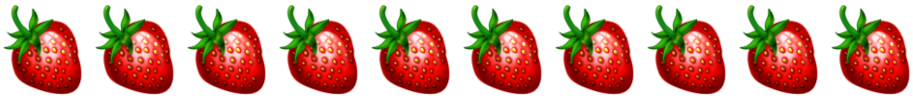
- 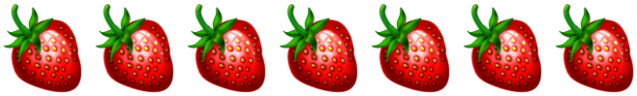