Represent numbers to 10

Question 1

Which picture shows 8 **strawberries**?

- 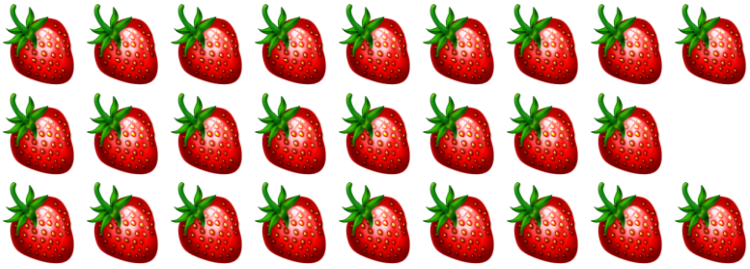
-
- 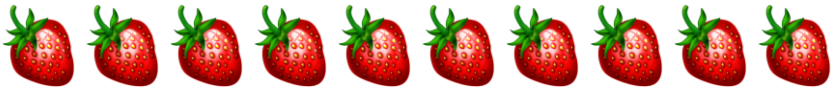

Qestion 2

Which picture shows **7 bowls of icecream**?

- 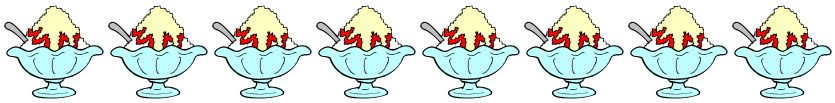
- 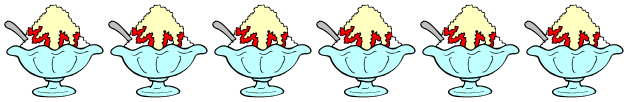
- 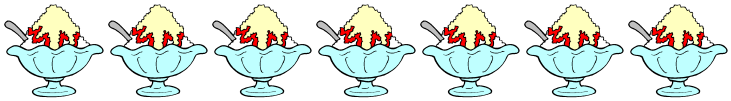

Question 3

Which picture shows 6 butterflies?

- 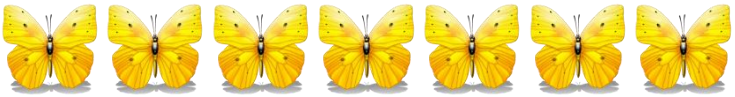
- 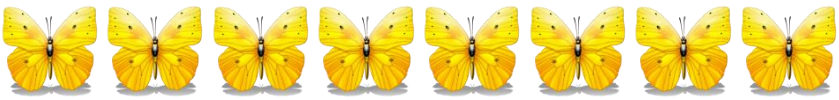
- 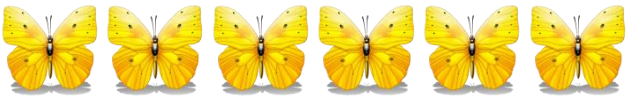

Question 4

Which picture shows **4 balls of yarn**?

- 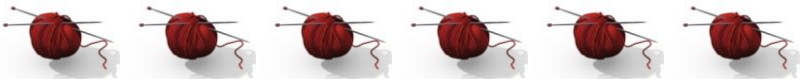
- 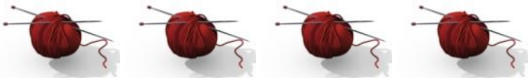
- 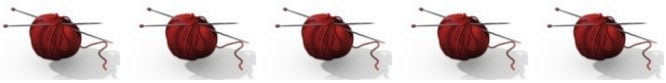