Represent numbers to 10

Question 1

Which picture shows **8** bikes?

- 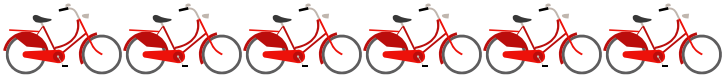
- 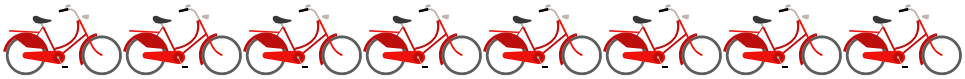
- 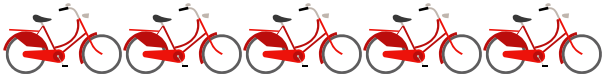

Question 2

Which picture shows **5** balls?

- 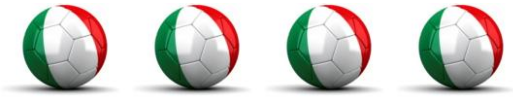
- 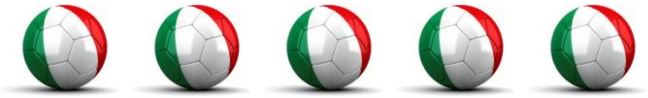
- 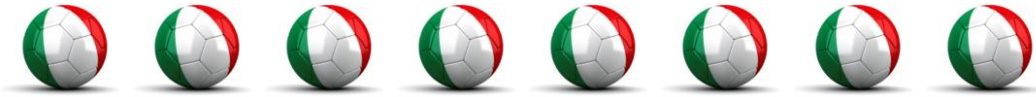

Question 3

Which picture shows **9** hot air balloons?

- 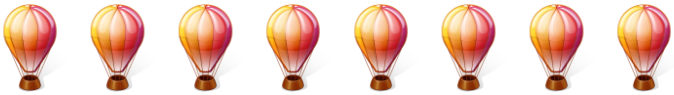
- 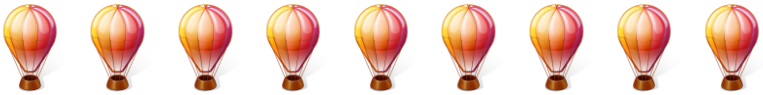
- 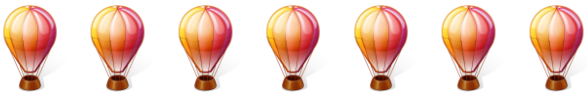

Question 4

Which picture shows **6** chicks?

- 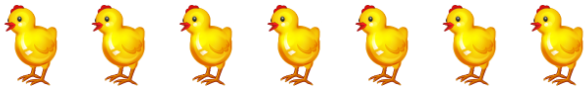
- 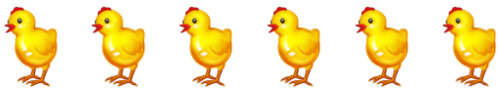
- 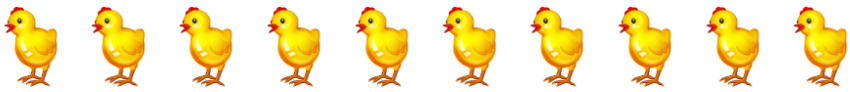