Name _____

K6Math.com

Date:_____

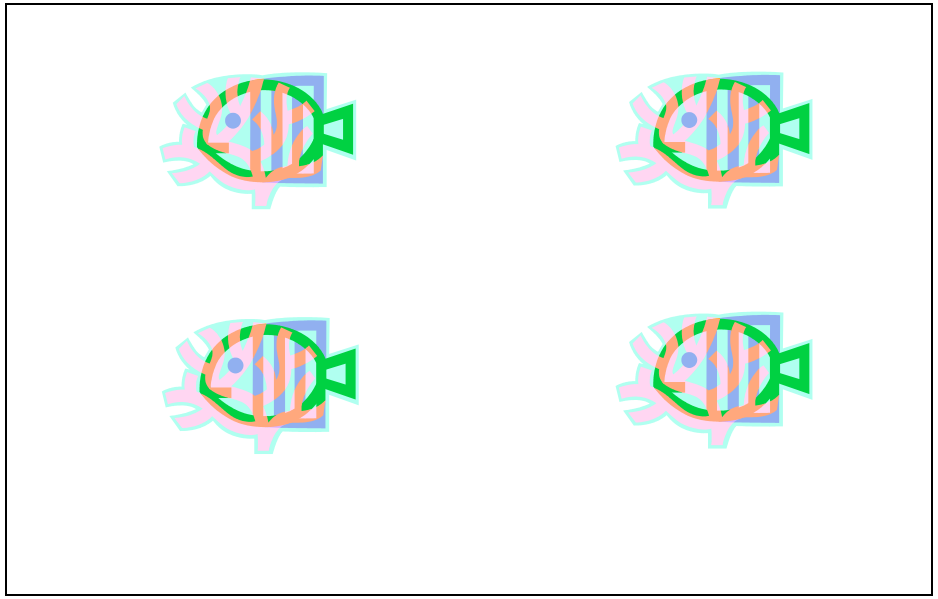

How many fish?

Circle the correct answer.

Write the number.

1 2 3 4 5

6 7 8 9 10

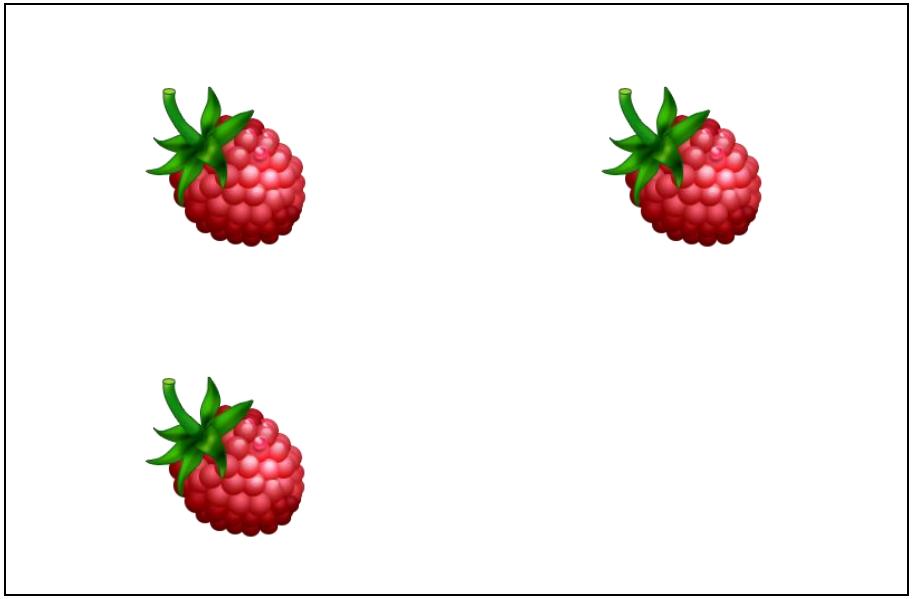

How many raspberries?

Circle the correct answer.

Write the number.

1 2 3 4 5

6 7 8 9 10

Name _____

K6Math.com

Date:_____

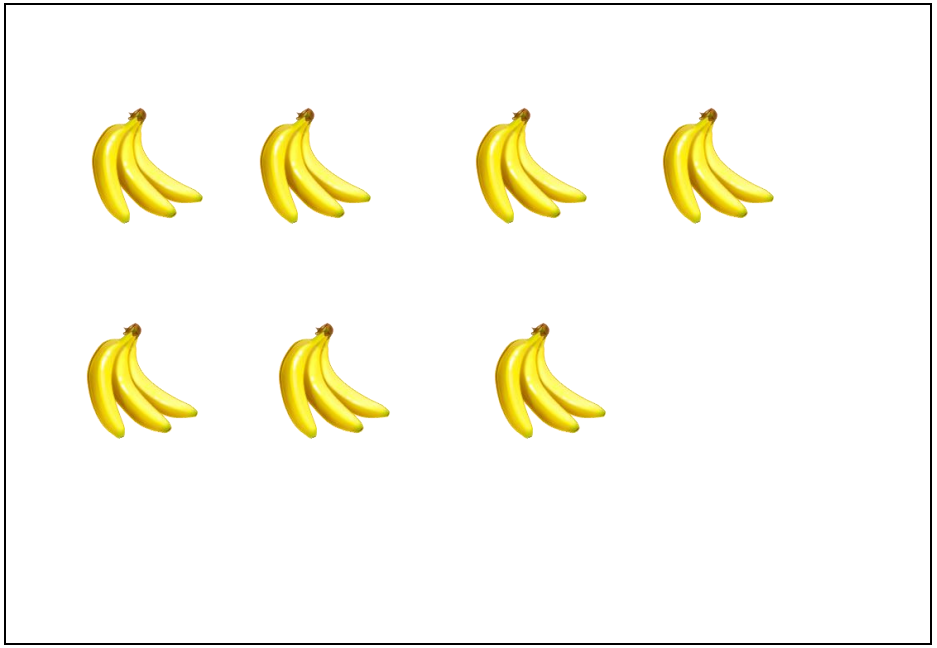

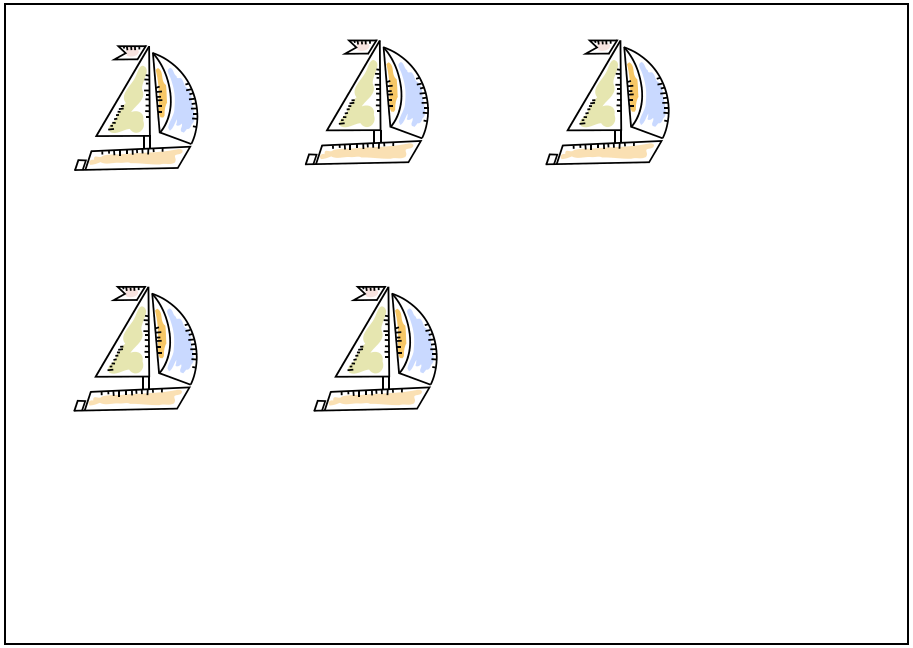

How many bananas?

Circle the correct answer.

Write the number.

1 2 3 4 5

6 7 8 9 10

How many boats?

Circle the correct answer.

Write the number.

1 2 3 4 5

6 7 8 9 10

Name _____

K6Math.com

Date:_____

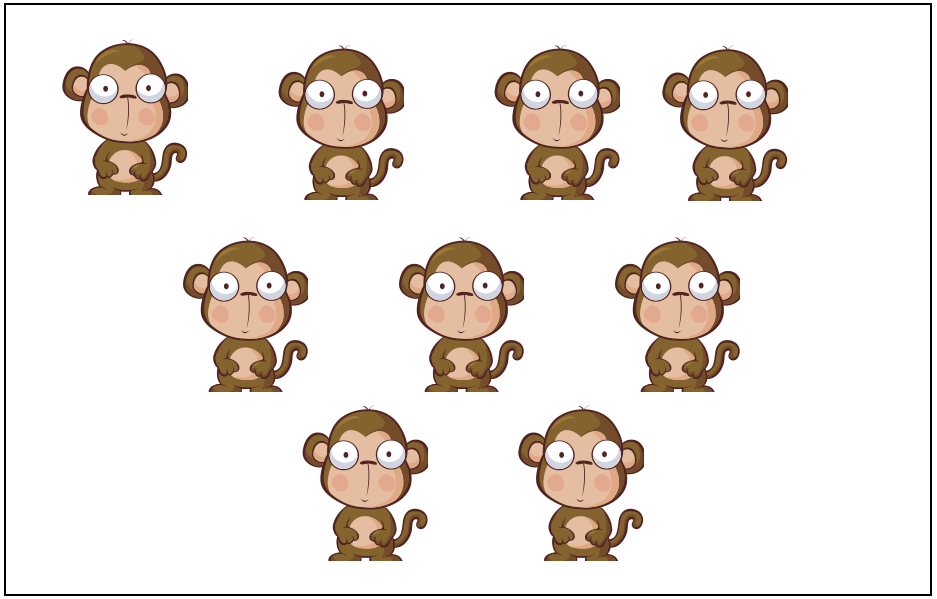

How many monkeys?

Circle the correct answer.

Write the number.

1 2 3 4 5

6 7 8 9 10

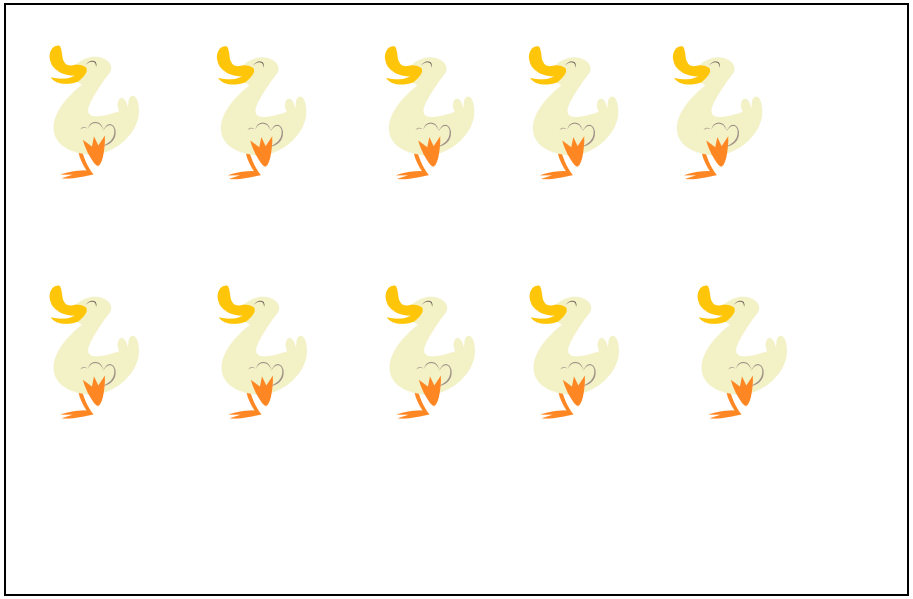

How many ducks?

Circle the correct answer.

Write the number.

1 2 3 4 5

6 7 8 9 10

Name _____

K6Math.com

Date:_____

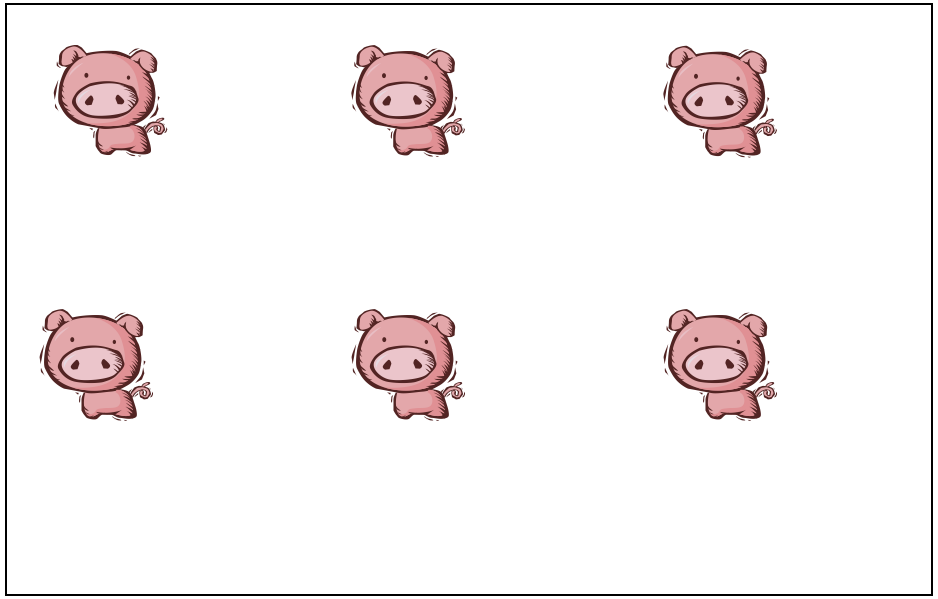

How many pigs?

Circle the correct answer.

Write the number.

1 2 3 4 5

6 7 8 9 10

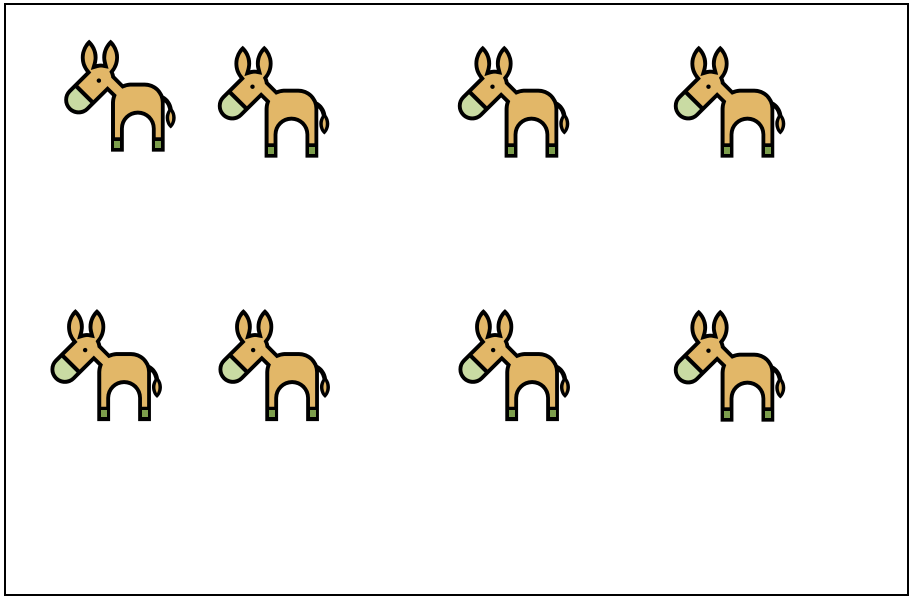

How many donkeys?

Circle the correct answer.

Write the number.

1 2 3 4 5

6 7 8 9 10

Name _____

K6Math.com

Date:_____

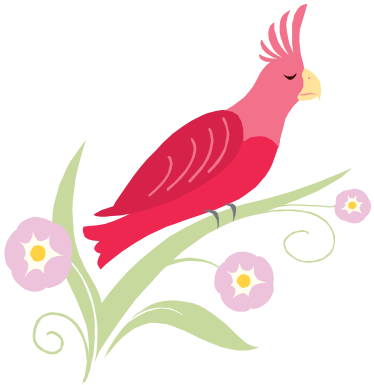

How many birds?

Circle the correct answer.

Write the number.

1 2 3 4 5

6 7 8 9 10

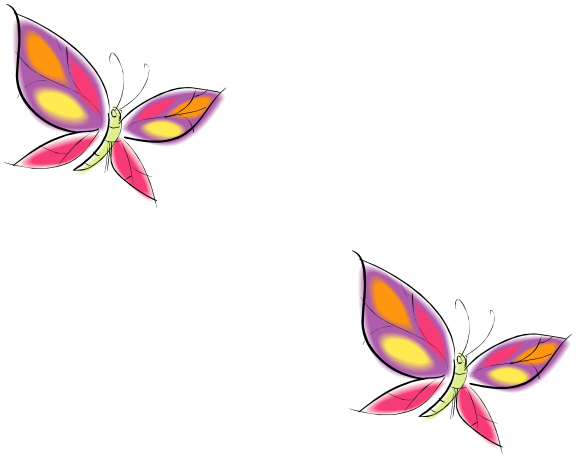

How many butterflies?

Circle the correct answer.

Write the number.

1 2 3 4 5

6 7 8 9 10