Name _____ K6Math.com Date:_____

Count the items then trace the number

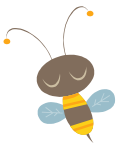	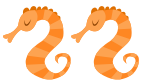	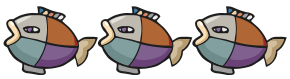	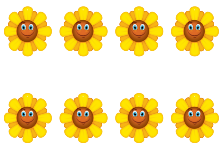
1	2	3	8
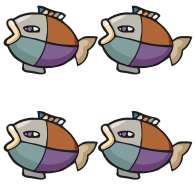	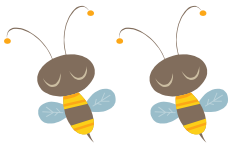	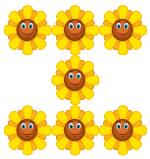	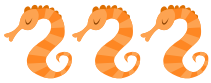
4	2	7	3
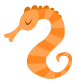	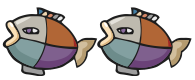	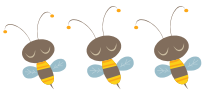	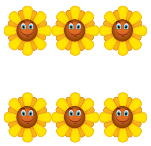
1	2	3	6

Name _____ K6Math.com Date:_____

Count the items then trace the number

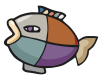	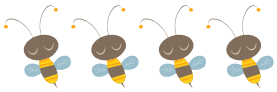	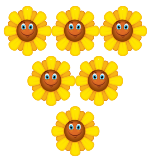	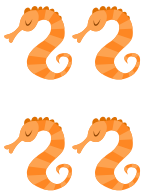
1	4	6	4
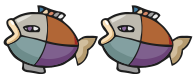	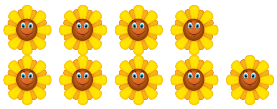	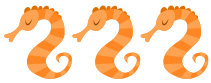	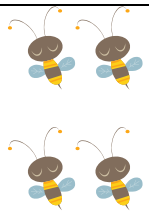
2	9	3	4
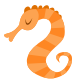	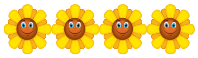	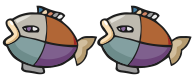	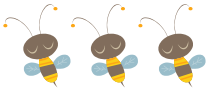
1	4	2	3

Name _____ K6Math.com Date:_____

Count the items then trace the number

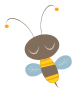	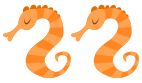	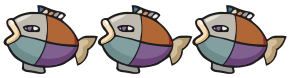	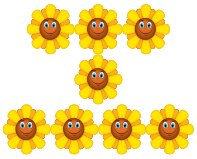
1	2	3	8
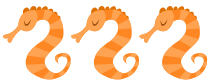	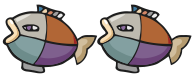	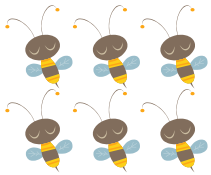	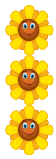
3	2	6	3
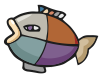	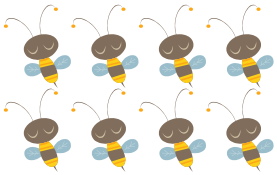	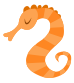	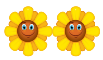
1	8	1	2

Name _____ K6Math.com Date:_____

Count the items then trace the number

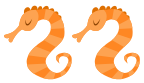	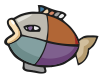	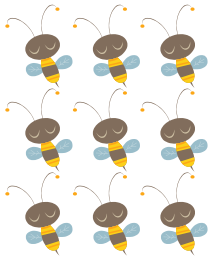	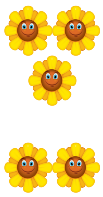
2	1	9	5
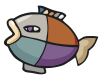	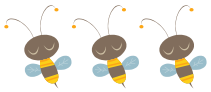	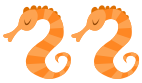	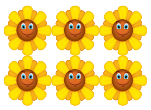
1	3	2	6
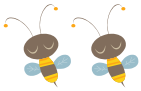	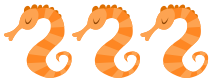	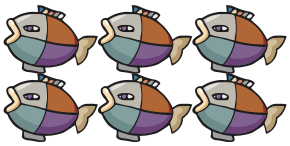	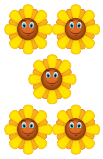
2	3	6	5

Name _____ K6Math.com Date:_____

Count the items then write the number

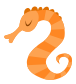	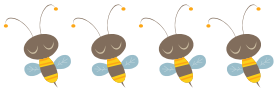	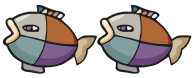	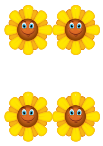
1	4	2	4
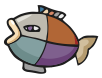	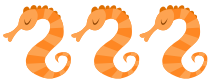	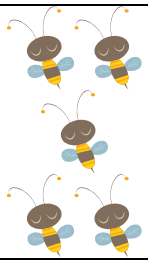	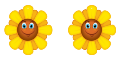
1	3	5	2
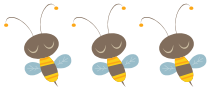	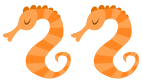	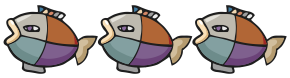	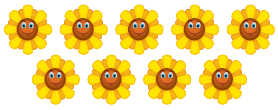
3	2	3	9

Name _____ K6Math.com Date:_____